Thursday 21st May 2020

L.O. to solve one-step problems including multiplication by 2, using pictorial representations.

Circle groups of 2.

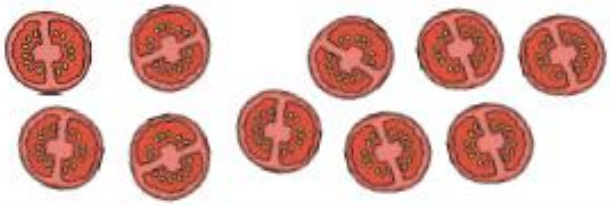	How many tomatoes? _____ How many groups_____
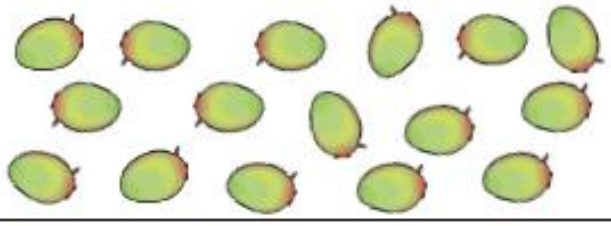	How many mangos?_____ How many groups_____
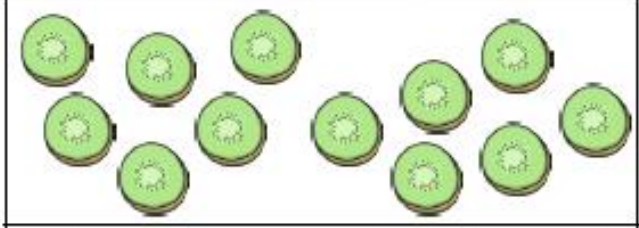	How many kiwis?_____ How many groups_____
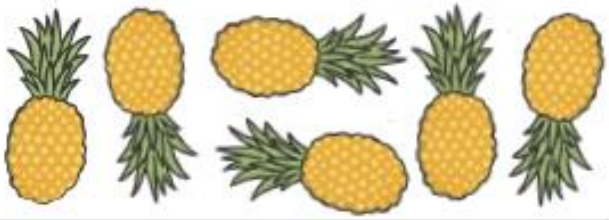	How many pineapples?_____ How many groups_____
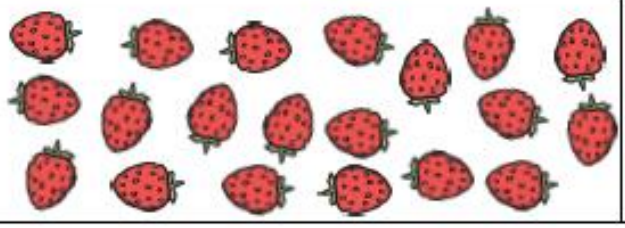	How many strawberries? _____ How many groups_____

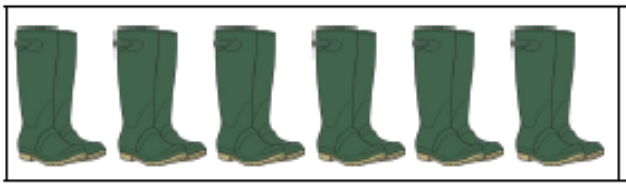

How many wellies? _____

How many children? _____

0 1 2 3 4 5 6 7 8 9 10 11 12 13 14 15 16 17 18 19 20

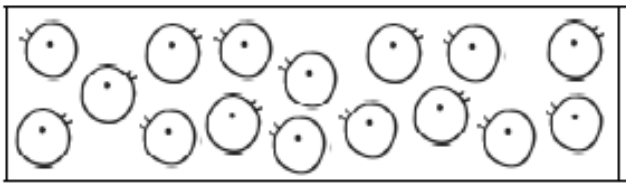

How many eyes? _____

How many people? _____

0 1 2 3 4 5 6 7 8 9 10 11 12 13 14 15 16 17 18 19 20

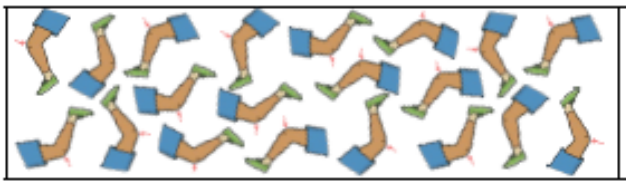

How many knees? _____

How many children? _____

0 1 2 3 4 5 6 7 8 9 10 11 12 13 14 15 16 17 18 19 20

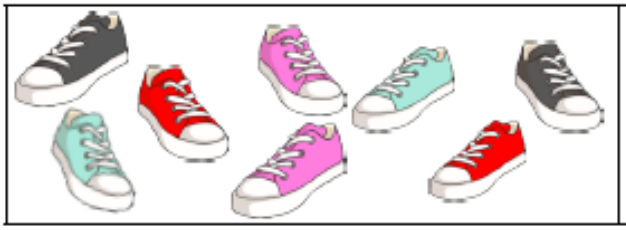

How many shoes? _____

If Alex puts one pair of shoes in each box, how many boxes will she need? _____

0 1 2 3 4 5 6 7 8 9 10 11 12 13 14 15 16 17 18 19 20

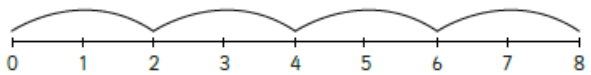

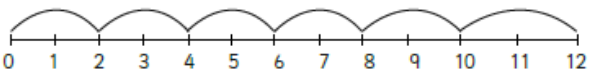

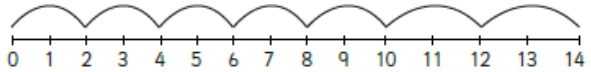

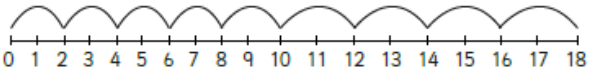

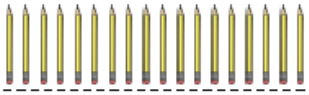

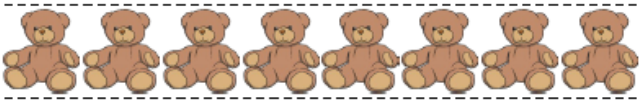

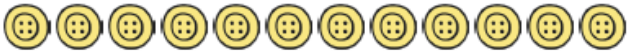

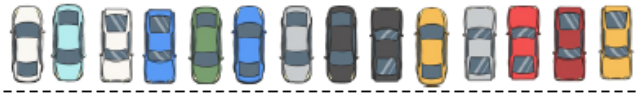

Cut and stick the number lines, pictures and questions into the correct box. Can you also answer the questions?

12	18
8	14

How many 2s make 12? _____

How many groups of 2 are in 18? _____

How many 2s are in 8? _____

14 groups into 2s. How many groups? _____